Pre-Junior Certificate Examination, 2016

Materials Technology (Wood)
Higher Level
Section A *(40 marks)*

Time: 2 hours

STUDENT'S NAME ☛	
SCHOOL'S NAME ☛	
TEACHER ☛	

School Stamp

Instructions

(a) *Answer* any ***sixteen*** *questions.*

(b) *All questions carry equal marks.*

(c) *Answer the questions in the spaces provided.*

(d) *This booklet* ***must*** *be handed up at the end of the examination.*

(e) *Write your name, your school's name and your teacher's name in the boxes provided and on all other pages used.*

Section A	
1	
2	
3	
4	
5(a) or 5(b)	
Total	

SECTION A - 40 MARKS

Answer any 16 questions from this Section. All questions carry equal marks.

1.

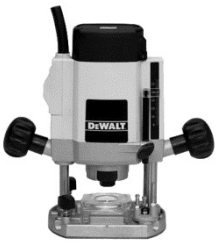

(i) Name the power tool shown.

NAME

(ii) Give **ONE** specific use for this tool.

USE

2.

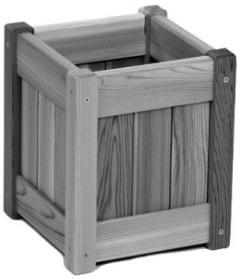

Name **THREE** categories of wood preservatives suitable to prolong the life of timber products that will be used outdoors.

1

2

3

3.

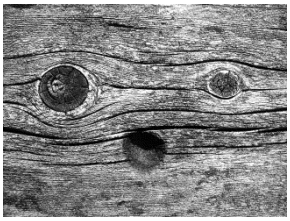

Wood knots are natural defects that occur in wood.

Name **THREE** other naturally occurring defects.

1

2

3

4.

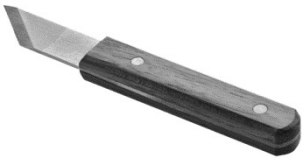

(i) Name the woodworking tool shown.

NAME

(ii) Give an appropriate use for this tool.

USE

5.

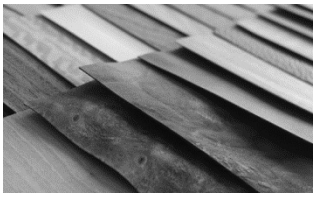

Veneers are used to decorate wooden artefacts.

Name **TWO** methods used to cut veneers from logs.

1 _____

2 _____

6.

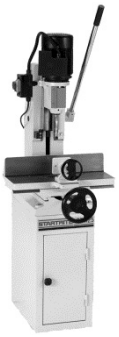

List **THREE** specific safety precautions that must be observed while using the mortice machine in the MTW workshop.

1 _____

2 _____

3 _____

7.

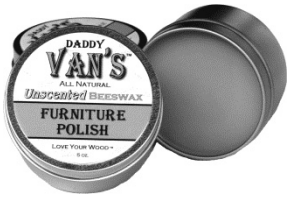

List **TWO** suitable methods of applying a beeswax finish to project work.

1 _____

2 _____

8.

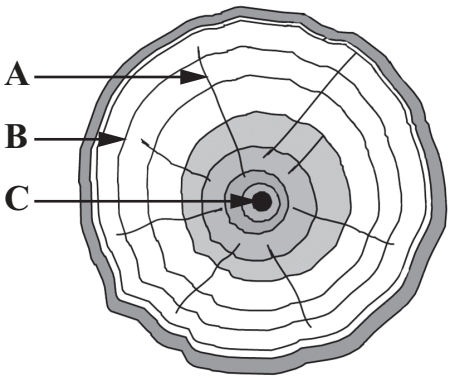

The diagram shows the cross section of a tree.

Name the parts labelled **A**, **B** and **C**.

A _____

B _____

C _____

9.

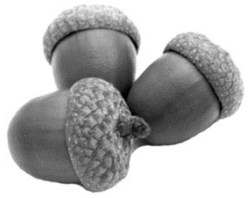

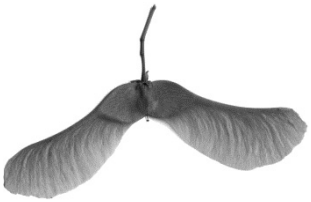

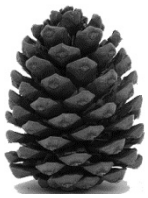

The diagrams show the seeds of three common Irish trees.
In the spaces provided below, name **each** tree.

10.

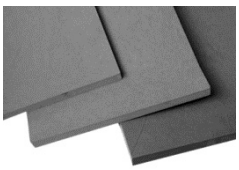

MDF is a manufactured board used extensively in the construction industry.

What do the letters MDF stand for?

M

D

F

11.

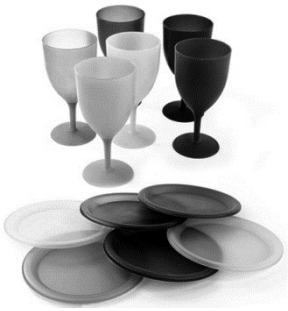

Thermoplastics can be remoulded many times.

(i) Name **TWO** thermoplastics.

1

2

(ii) What is the name given to plastics that can be moulded only once?

NAME

12.

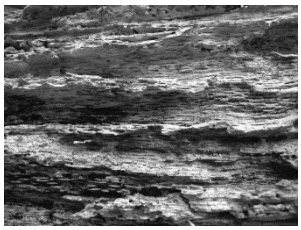

Several species of fungi attack wood and cause it to decay.

(i) Name **ONE** species of fungus.

NAME

(ii) List **TWO** conditions necessary for a fungus to develop.

1

2

13. The letters FSP are associated with drying of timber.

What do the letters FSP stand for?

F

S

P

14.

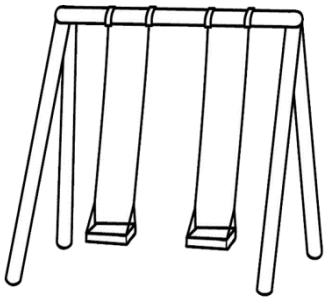

The diagram shows a children's swing set. When in use, forces are exerted on the supporting legs and swing ropes.

In the spaces provided name these forces

LEGS

ROPES

15.

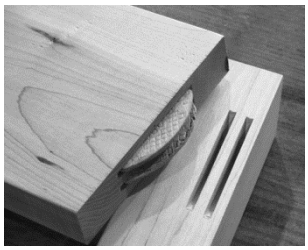

The diagram shows a **Biscuit Joint**.

Name **THREE** suitable adhesives that can be used to bond the pieces together securely.

1

2

3

16.

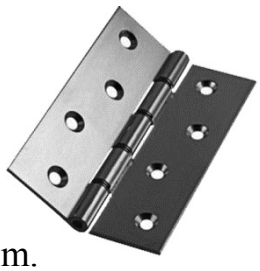

The fitting shown is to be used on an external door

(i) Name the fitting.

NAME

(ii) Name **TWO** suitable metals to manufacture this fitting from.

1

2

17.

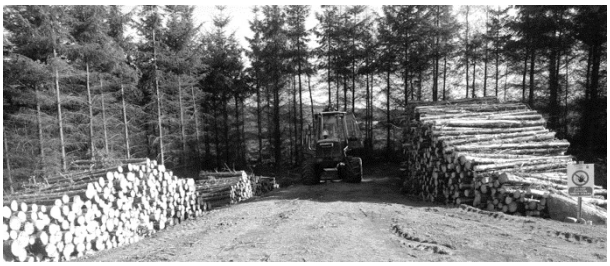

Thinning is an important stage in the management of a forestry.

(i) Briefly explain the purpose of thinning.

PURPOSE

(ii) Give **ONE** suitable use for the thinnings.

USE

18.

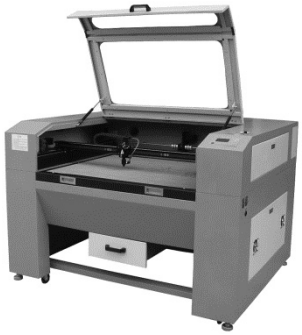

Cutting machines are capable of producing fast, accurate components for project work. This can be referred to as a CAM process.

What do the letters CAM stand for?

C

A

M

19.

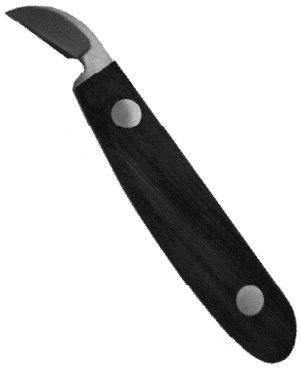

(i) Name the woodworking tool shown.

NAME

(ii) State the process associated with its use.

PROCESS

20.

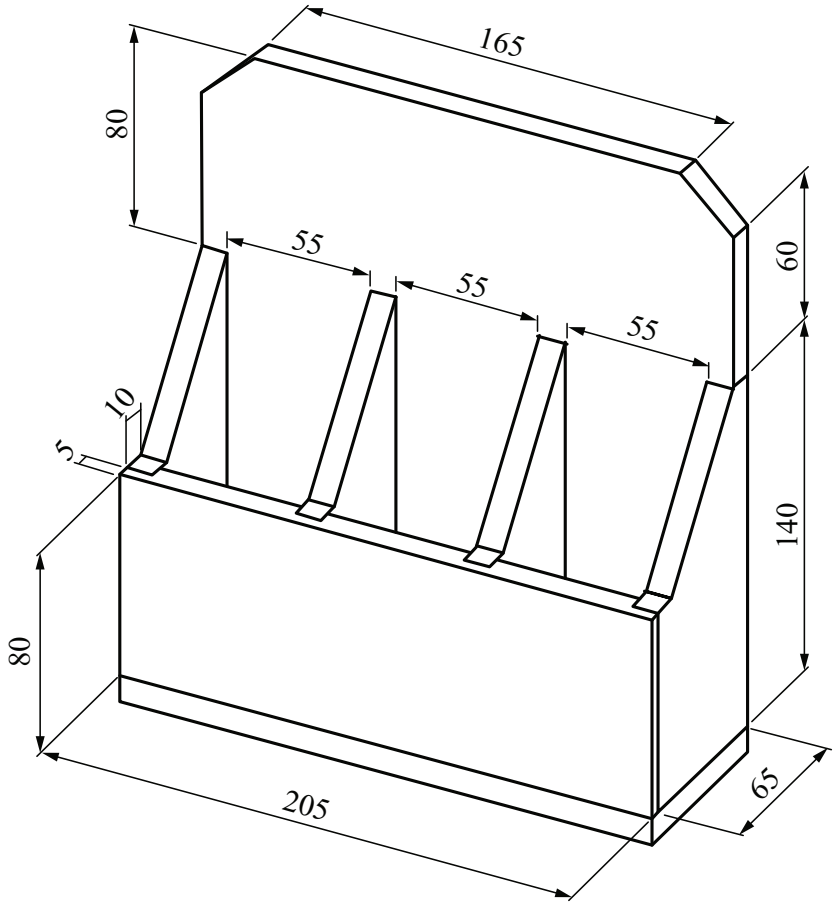

The dimensioned drawing below shows a kitchen utensil holder made from red deal.

All material is 10mm thick.

Complete the given cutting list.

Description	Quantity	Length	Width	Thickness
Front	1		80	10
Back	1	205		10
Base	1	205		10
Dividers		140		10

This booklet must be handed up at the end of the examination.

Blank Page